Printable assessments
CAMI Mathematics: Grade 5

Properties of 3D Shapes

1. Identify the following shapes.

Object	Name
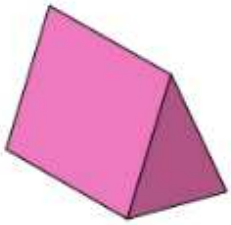	
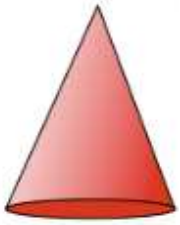	
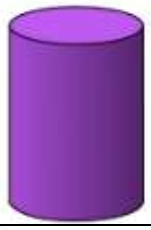	
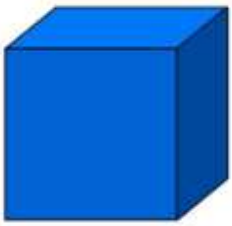	
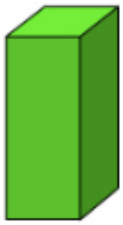	

P.O.Box 1260 Cresta 2118 www.camiweb.com
Tel (011)476 2020 Fax(011)476 6824

Printable assessments
CAMI Mathematics: Grade 5

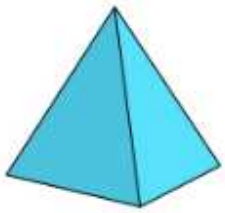	

2. Complete the table.

Shape	Number of vertices	Number of faces	Number of edges
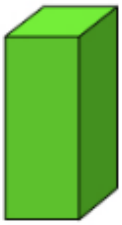			
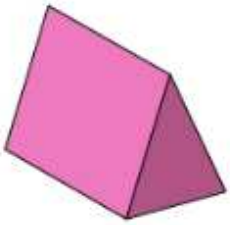			
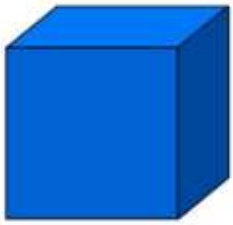			

P.O.Box 1260 Cresta 2118 www.camiweb.com
Tel (011)476 2020 Fax(011)476 6824

Printable assessments
CAMI Mathematics: Grade 5

MEMO

1. Identify the following shapes. [8.1.2.3]

Object	Name
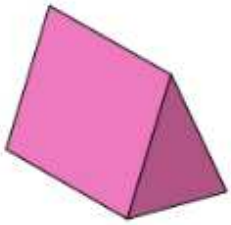	Triangular prism
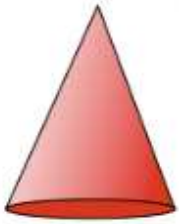	Cone
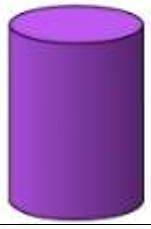	Cylinder
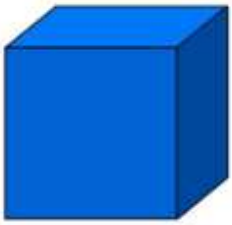	Cube
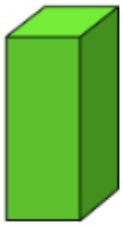	Rectangular prism

P.O.Box 1260 Cresta 2118 www.camiweb.com
Tel (011)476 2020 Fax(011)476 6824

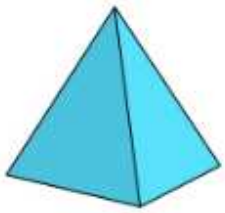	Piramid

2. Complete the table. [8.1.2.5]

Shape	Number of vertices	Number of faces	Number of edges
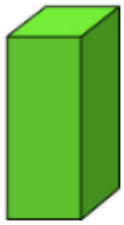	8	6	12
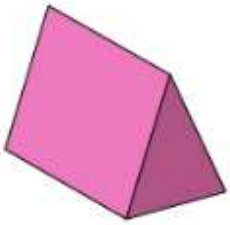	6	5	9
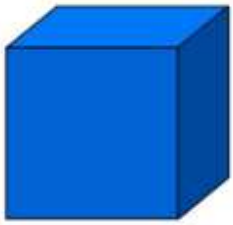	8	6	12